Picture Representation	How many parts are in this whole?	Fraction	How can we say this?	Equivalent Fractions
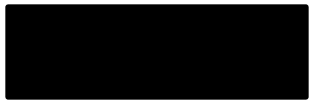	1 Whole	**1**	**one whole**	
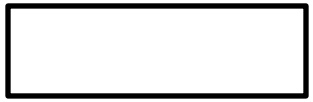				
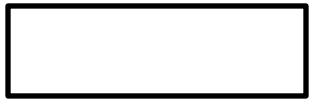				
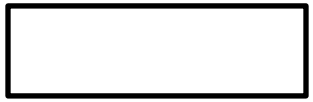				
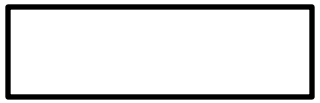				

Picture Representation	How many parts are in this whole?	Fraction	How can we say this?	Equivalent Fractions